Name: Klasse: Datum:

Welches Bauwerk gehört zur Teileliste? 1.2

Suche zu jeder Teileliste von A bis L unten das passende Bauwerk! Schreibe die Lösungszahl in das Feld neben der Aufgabe! Male dann im Kontrollbild die Lösungsfelder in den angegebenen Farben aus!

Teilelisten

A rot	2	0	0	2
B blau	0	1	1	2
C gelb	1	2	0	1
D rot	0	1	2	1
E blau	0	2	2	0
F gelb	0	2	1	1
G rot	0	0	2	2
H blau	0	2	0	2
I gelb	1	0	1	2
J rot	2	1	0	1
K blau	2	2	0	0
L gelb	1	1	0	2

Kontrollbild

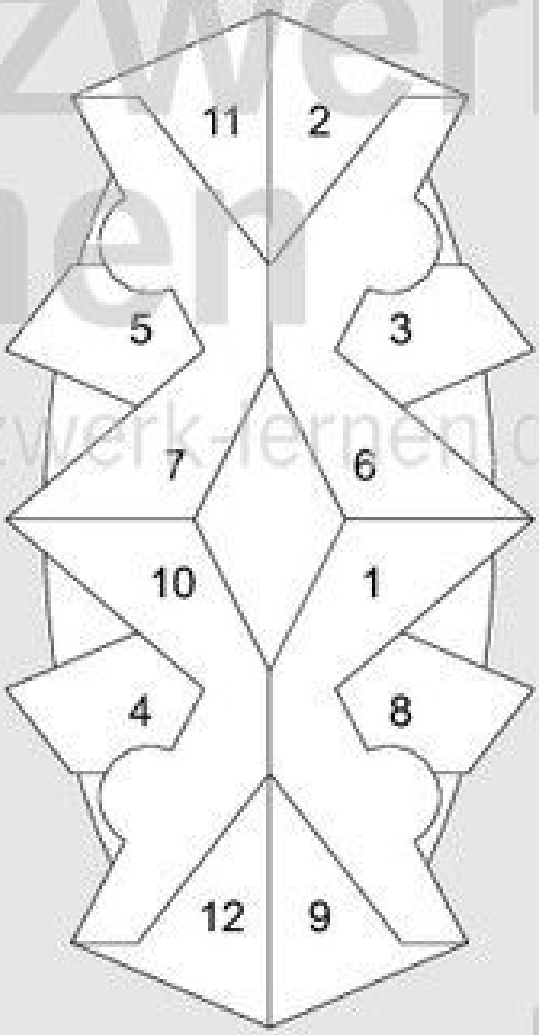

Bauwerke

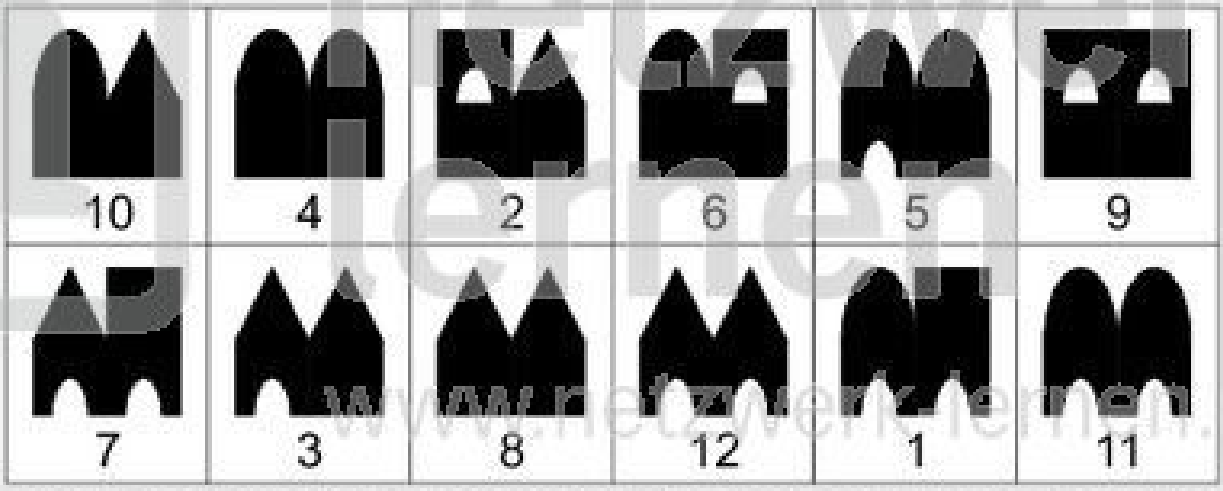

netzwerk lernen
www.netzwerk-lernen.de
zur Vollversion

Name: Klasse: Datum:

Welches Bauwerk gehört zur Teileliste? 1.2 (L)

blau rot gelb

Teillisten

A rot	2	0	0	2	4
B blau	0	1	1	2	2
C gelb	1	2	0	1	1
D rot	0	1	2	1	3
E blau	0	2	2	0	12
F gelb	0	2	1	1	7
G rot	0	0	2	2	8
H blau	0	2	0	2	9
I gelb	1	0	1	2	10
J rot	2	1	0	1	5
K blau	2	2	0	0	11
L gelb	1	1	0	2	6

Kontrollbild

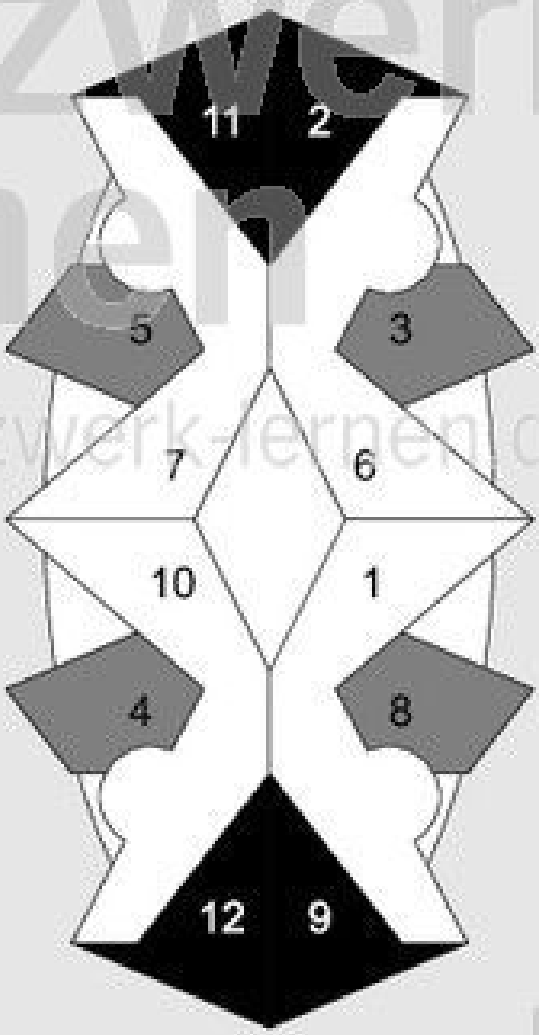

Bauwerke

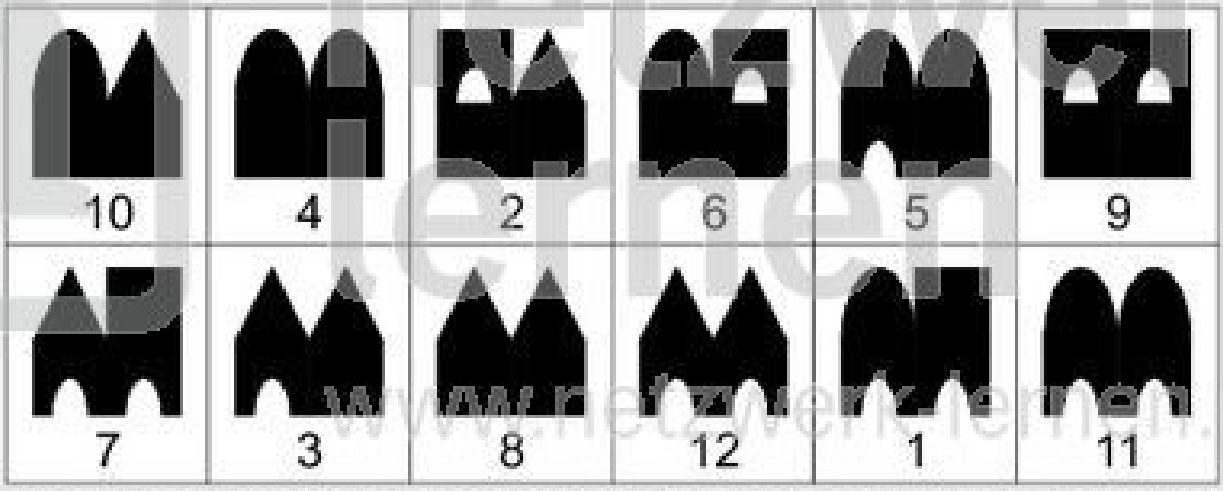

netzwerk lernen
www.netzwerk-lernen.de
netzwerk lernen
zur Vollversion