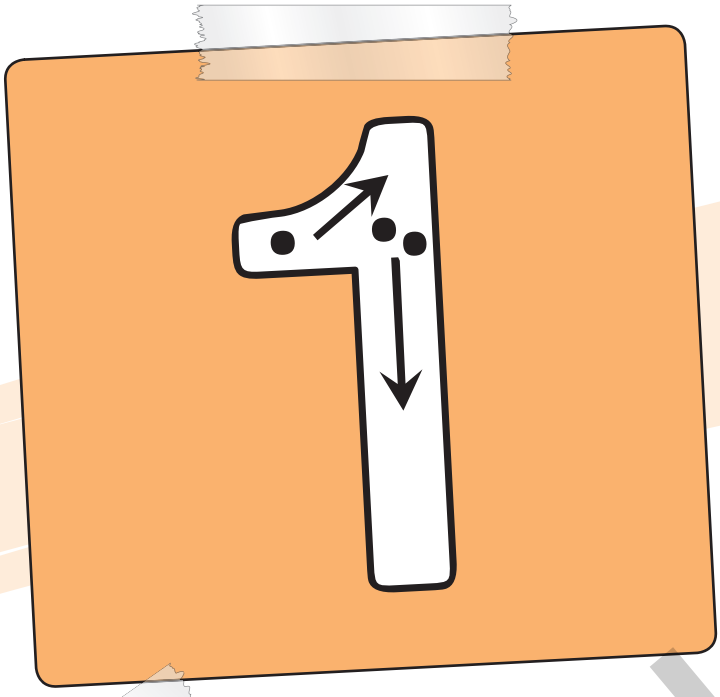

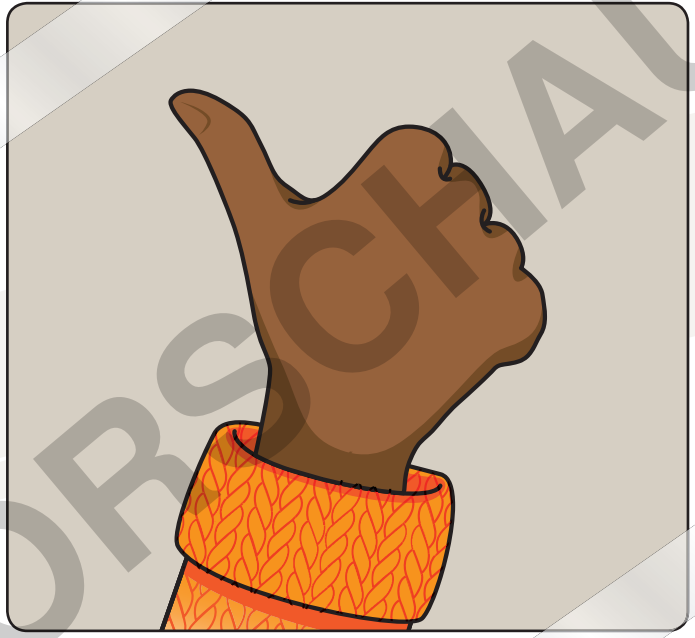

VORSCHAU

netzwerk lernen

zur Vollversion

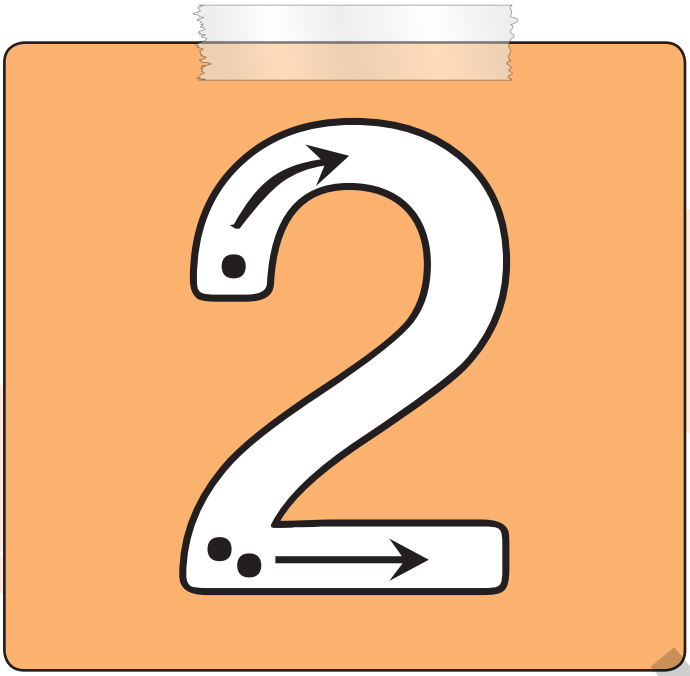

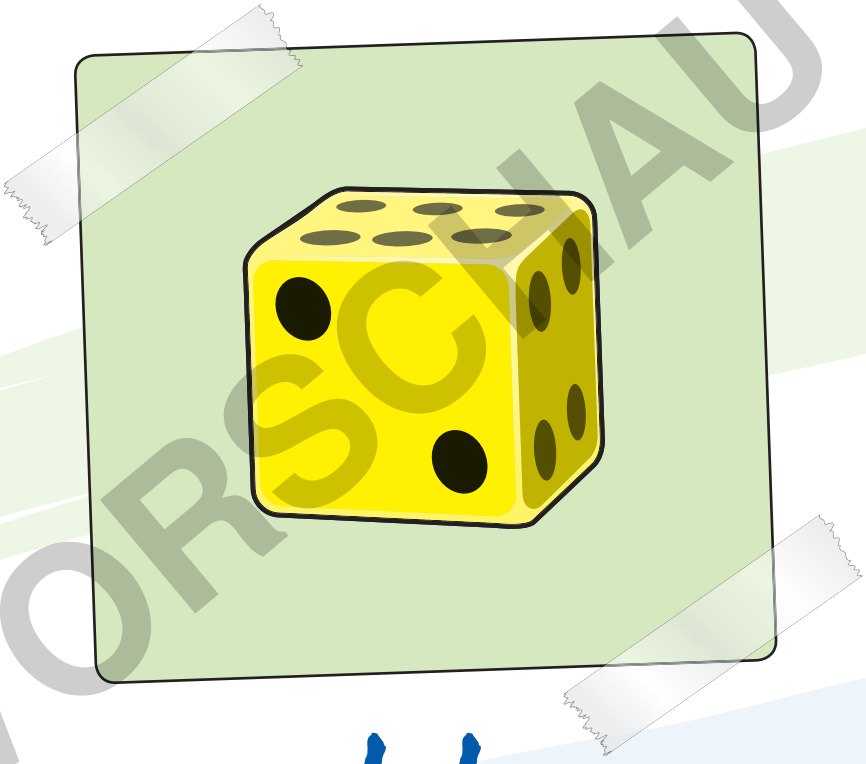

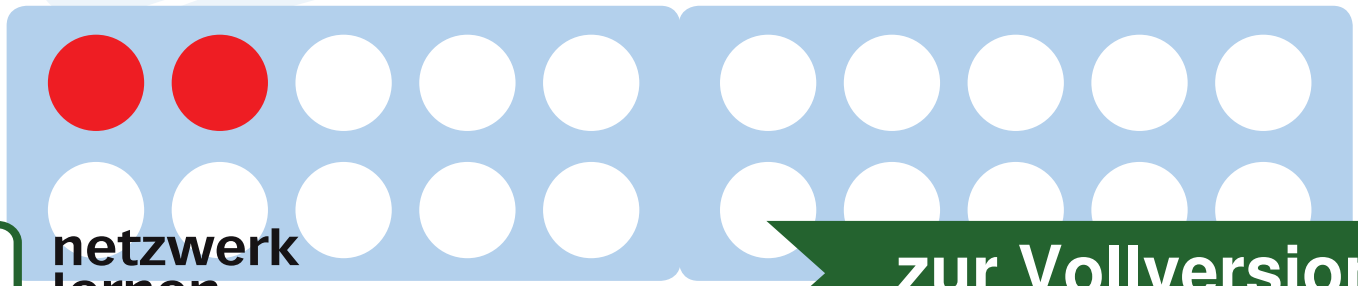

VORSCHAU

netzwerk lernen

zur Vollversion

netzwerk lernen

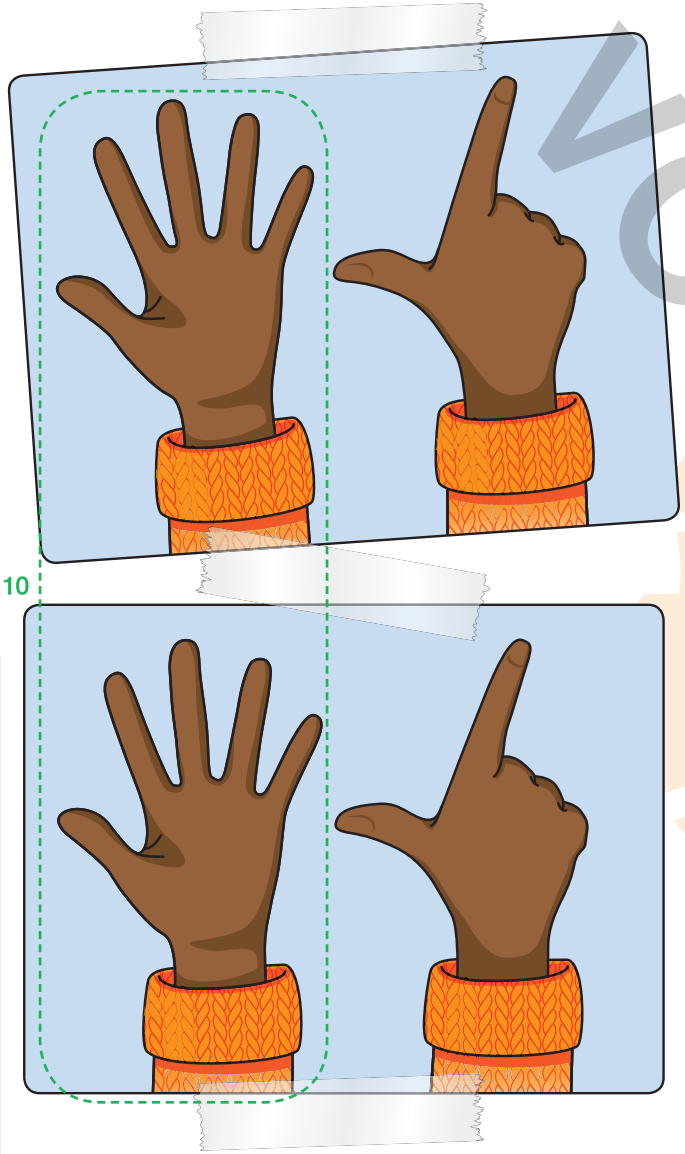

Verdoppelungsaufgabe

7	+	7	=	1	4

VORSCHAU

zur Vollversion

netzwerk lernen

Aufgabe mit Fünf

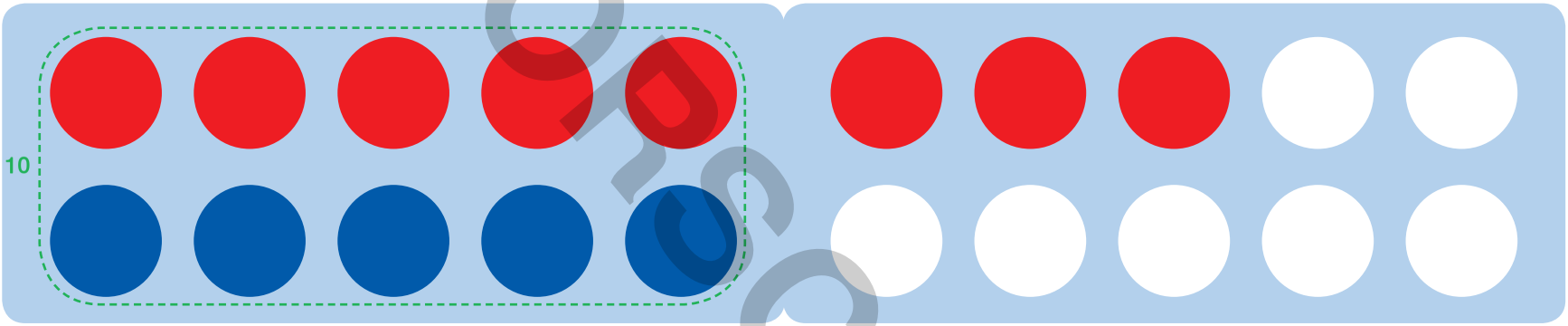

8	+	5	=	1	3

VORSCHAU

zur Vollversion

netzwerk lernen

Plus- und Malaufgaben

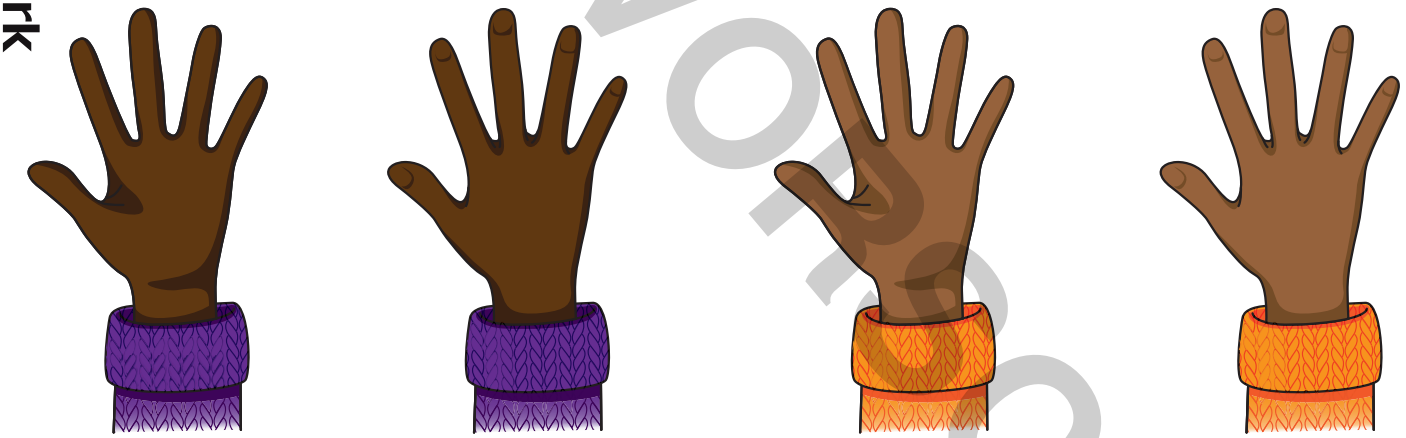

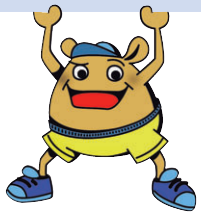

5	+	5	+	5	+	5	=	2	0

Sprich: 4 mal 5 gleich 20

4	·	5	=	2	0

VORSCHAU

zur Vollversion

netzwerk lernen

Plus- und Malaufgaben

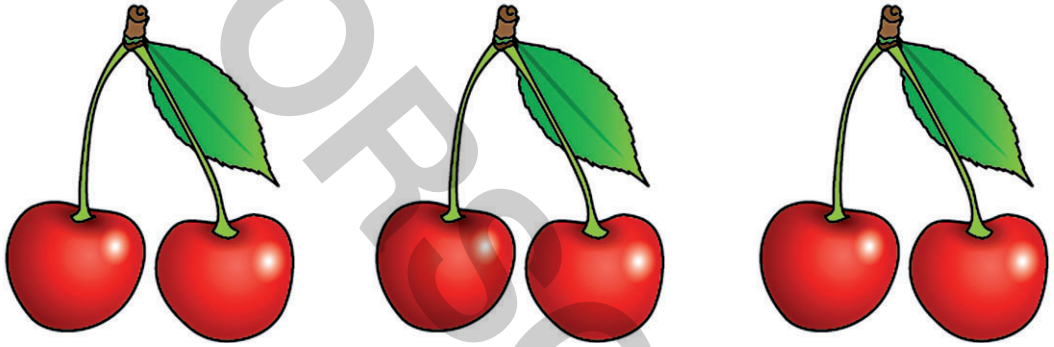

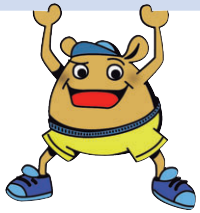

2	+	2	+	2	=	6

Sprich: 3 mal 2 gleich 6

3	·	2	=	6

VORSCHAU

zur Vollversion

netzwerk lernen

Kernaufgaben: Folge der 2

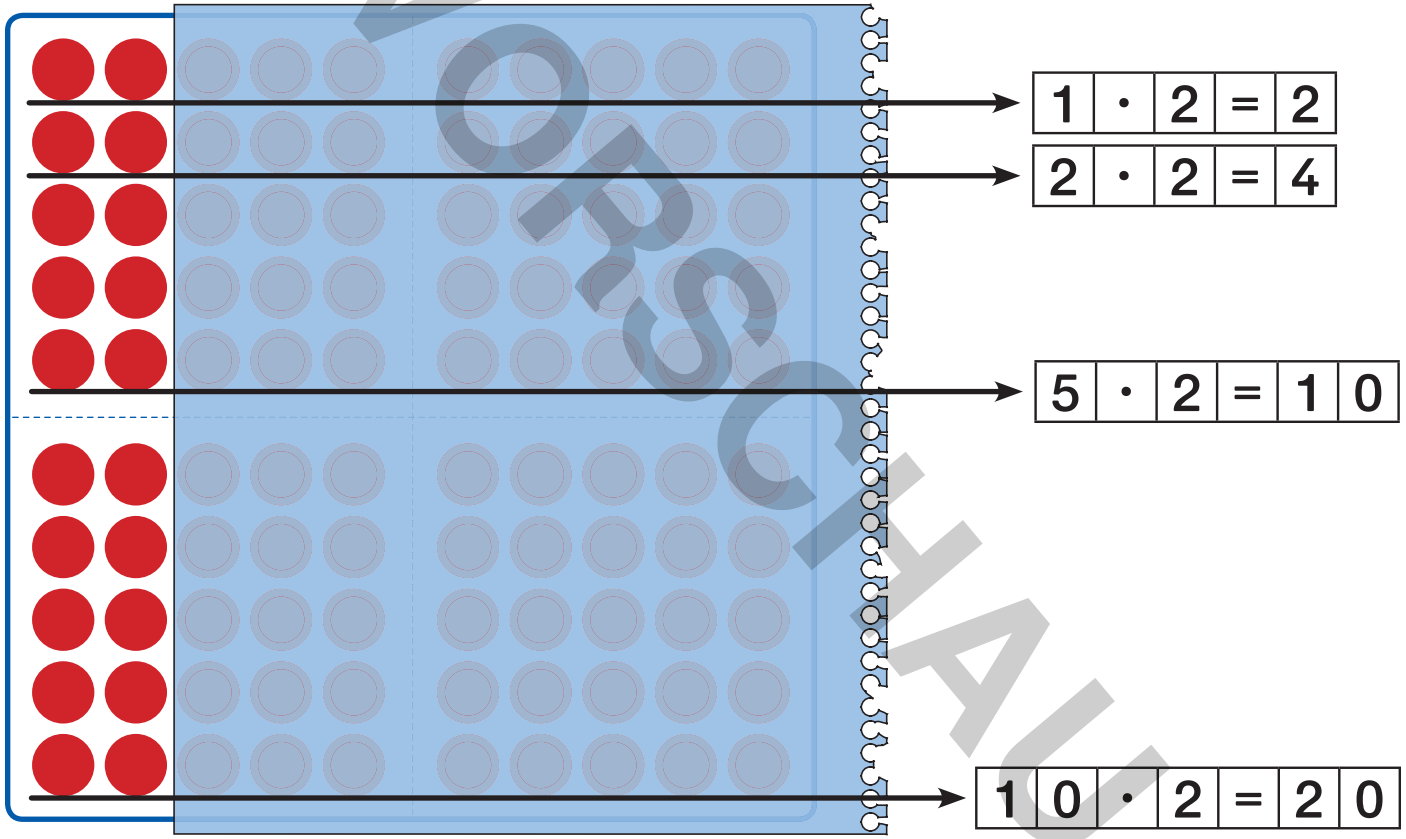

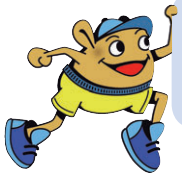

Wenn du die Kernaufgaben kennst, kannst du sie für andere Malaufgaben nutzen.

VORSCHAU

zur Vollversion