Name: Klasse: Datum:

Raumlage-Rätsel 1.2

Kreuze bei jeder Aufgabe an, an welcher Stelle in der Matrix sich das abgebildete Objekt befindet. Male das zugehörige Feld im Kontrollbild farbig aus!

1

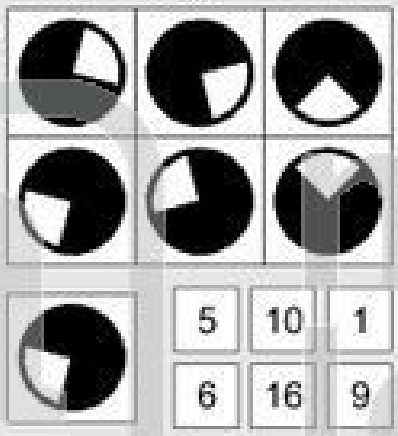

2

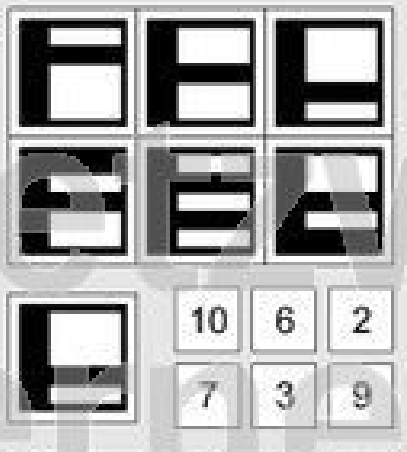

3

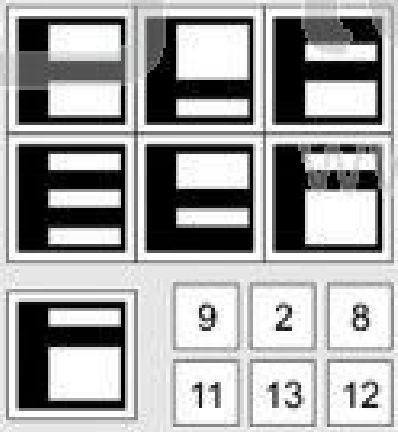

4

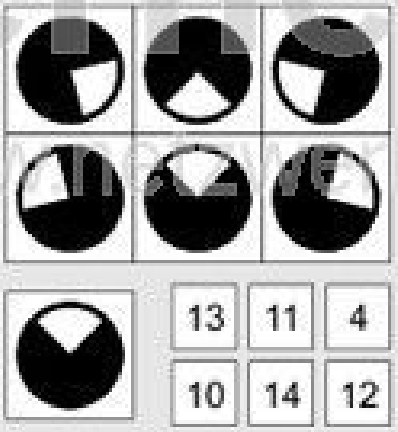

5

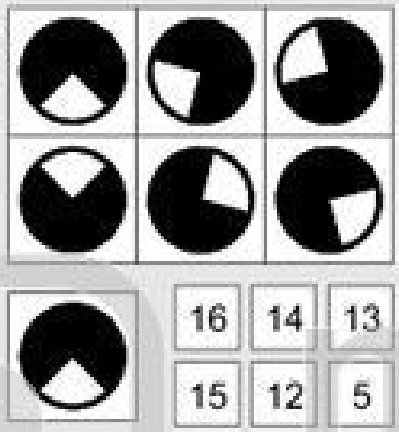

6

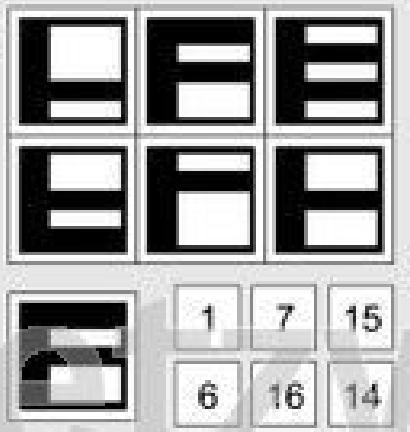

7

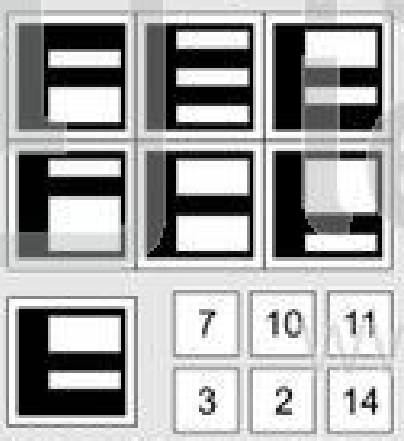

8

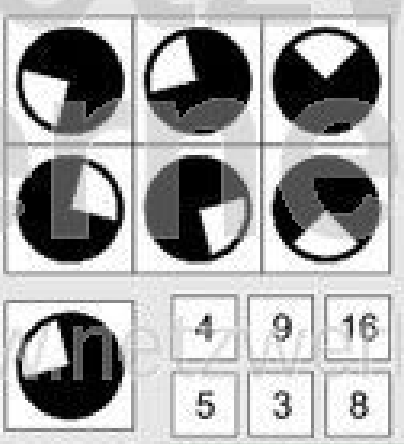

Kontrollbild

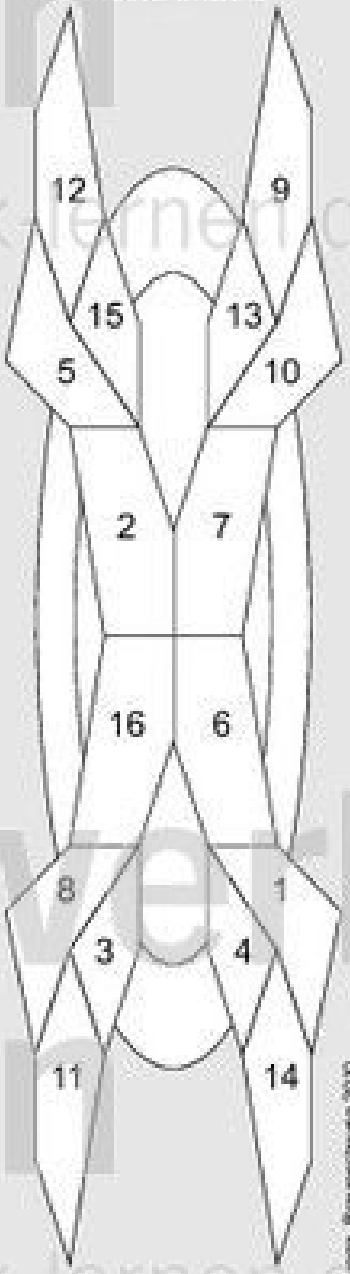

© Michael Linde, Braunschweig 2010

netzwerk lernen
zur Vollversion

Name: Klasse: Datum:

Raumlage-Rätsel 1.2 (Lösung)

Kreuze bei jeder Aufgabe an, an welcher Stelle in der Matrix sich das abgebildete Objekt befindet. Male das zugehörige Feld im Kontrollbild farbig aus!

1

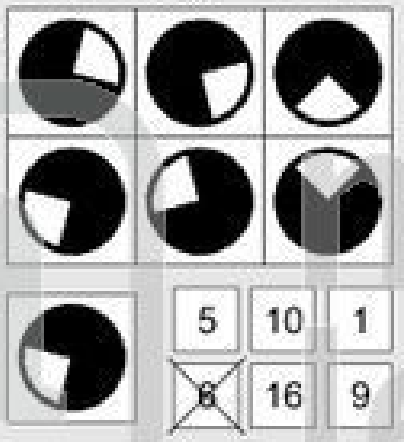

2

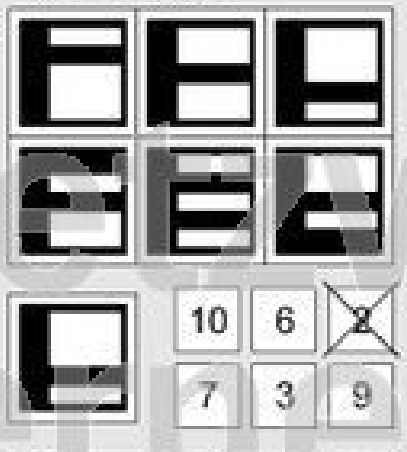

3

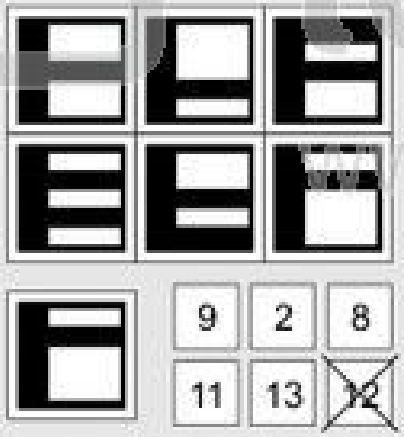

4

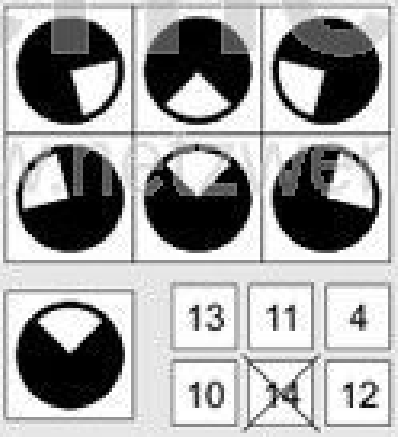

5

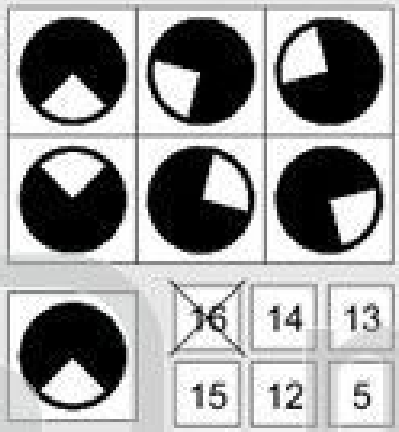

6

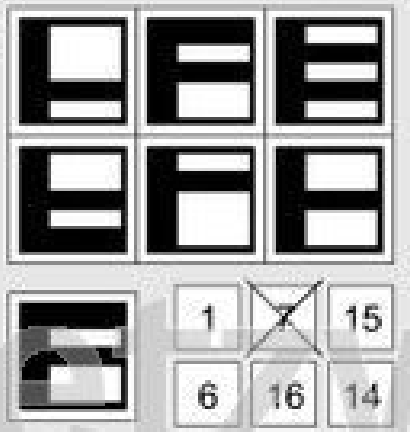

7

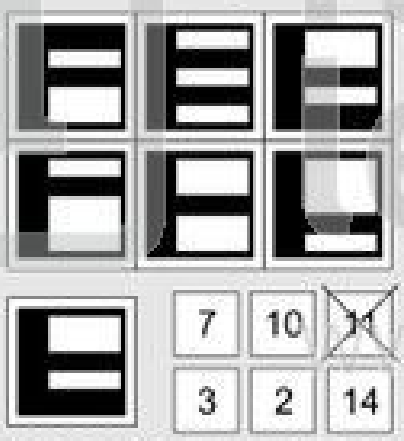

8

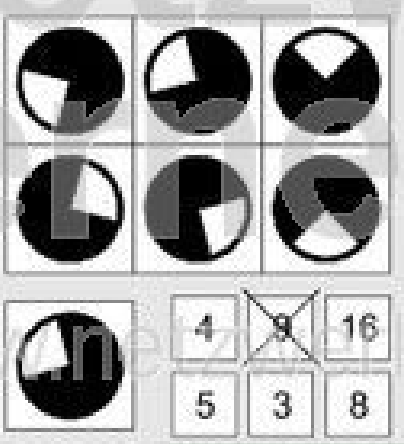

Kontrollbild

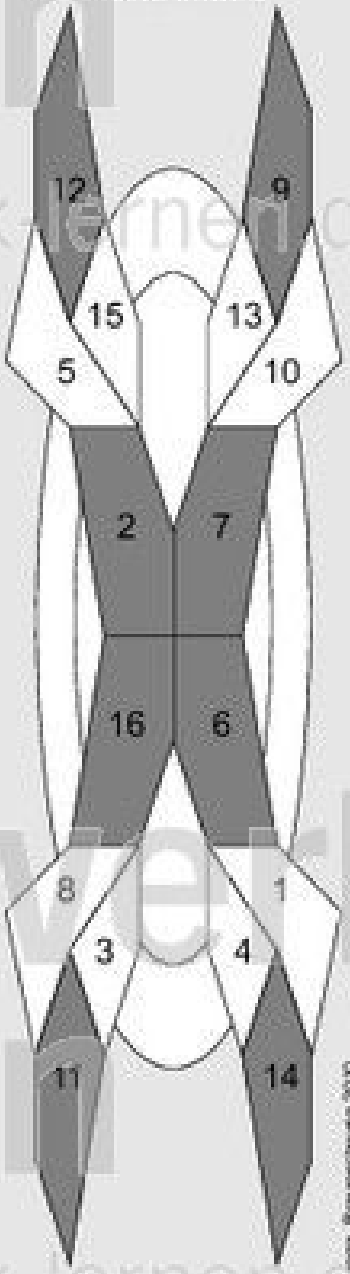

© Michael Linde, Braunschweig 2010

netzwerk lernen
zur Vollversion